Lesson 22

Objective: Generate simple equivalent fractions by using visual fraction models and the number line.

Suggested Lesson Structure

Fluency Practice	(12 minutes)
Application Problem	(8 minutes)
Concept Development	(30 minutes)
Student Debrief	(10 minutes)
Total Time	**(60 minutes)**

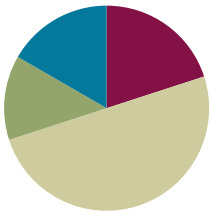

Fluency Practice (12 minutes)

- Whole Number Division **3.OA.7** (8 minutes)
- Counting by Fractions Equal to Whole Numbers on the Number Line **3.NF.3a** (4 minutes)

Whole Number Division (8 minutes)

Materials: (S) Blank paper

Note: This activity supports fluency with division. Steps 1 and 2 are timed for two minutes each. Step 3 is timed for one minute of testing for each partner. Step 4 is timed for two minutes.

1. Students self-select a number and write a set of multiples up to that number's multiple of 10 vertically down the left-hand side of the page (e.g., 6, 12, 18, 24, 30, 36, 42, 48, 54, 60).
2. Select a multiple, and divide it by the original number (e.g., 24 ÷ 6 = 4).
3. Change papers and test a partner by selecting multiples out of order (e.g., "What is 24 ÷ 6?" "What is 54 ÷ 6?" "What is 12 ÷ 6?").
4. Redo Steps 1 and 2 to see improvement.

Counting by Fractions Equal to Whole Numbers on the Number Line (4 minutes)

Materials: (S) Personal white board

Note: This activity reviews the concept of naming equivalent fractions on the number line from Lesson 21.

T: (Project a number line partitioned into 12 thirds.) Count by thirds. (Write fractions as students count.)

S: 1 third, 2 thirds, 3 thirds, 4 thirds, 5 thirds, 6 thirds, 7 thirds, 8 thirds, 9 thirds, 10 thirds, 11 thirds, 12 thirds.

This work is derived from Eureka Math ™ and licensed by Great Minds. ©2015-Great Minds. eureka math.org
This file derived from G3-M5-TE-1.3.0-06.2015
This work is licensed under a Creative Commons Attribution-NonCommercial-ShareAlike 3.0 Unported License.

T: On your personal white board, write the fractions equal to whole numbers in order from least to greatest. Continue beyond those shown on our number line if you finish early.

S: (Write $\frac{3}{3}$, $\frac{6}{3}$, $\frac{9}{3}$, and $\frac{12}{3}$.)

Continue with the following possible sequence: halves and fourths.

Application Problem (8 minutes)

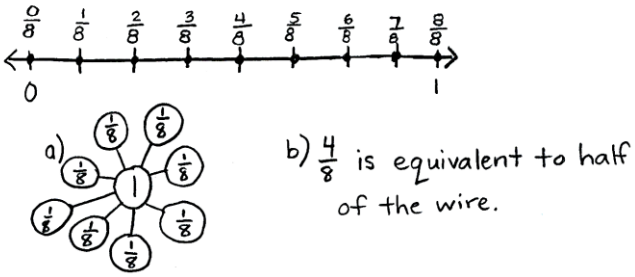

Mr. Ramos wants to put a wire on the wall. He puts 9 nails equally spaced along the wire. Draw a number line representing the wire. Label it from 0 at the start of the wire to 1 at the end. Mark each fraction where Mr. Ramos puts each nail.

a. Build a number bond with unit fractions to 1 whole.

b. Write the fraction of the nail that is equivalent to $\frac{1}{2}$ of the wire.

Note: This problem reviews placing fractions on a number line, decomposing 1 whole into unit fractions, and naming equivalent fractions. The first nail is located at $\frac{0}{8}$, which represents no length of wire. This results in 9 nails rather than 8 nails, even though the number line is partitioned into eighths. Watch for and discuss misconceptions that arise.

Concept Development (30 minutes)

Materials: (S) Math journal or fraction strips made in Lesson 21, new $4\frac{1}{4}$-inch × 1-inch fraction strips (3 per student), crayons, personal white board, glue

T: Take out your math journal, and turn to the page where you glued your fraction strips yesterday. Name the fraction that is equivalent to 1 third.

S: $\frac{2}{6}$.

T: Now, name the fractions that are equivalent to 1 half.

S: $\frac{2}{4}$, $\frac{4}{8}$, and $\frac{3}{6}$.

T: During our Debrief yesterday, I challenged you to find another fraction equivalent to 1 half, even though it wasn't shaded. You came up with $\frac{3}{6}$.

NOTES ON MULTIPLE MEANS OF ENGAGEMENT:

Students working below grade level may alternatively use two fraction strips—one partitioned into sixths, the other partitioned into fourths—to compare 3 sixths and 2 fourths. Or, have students draw number lines on personal white boards so that they may erase partitioned sixths before partitioning fourths.

This work is derived from Eureka Math ™ and licensed by Great Minds. ©2015-Great Minds. eureka math.org
This file derived from G3-M5-TE-1.3.0-06.2015
This work is licensed under a Creative Commons Attribution-NonCommercial-ShareAlike 3.0 Unported License.

T: Now, I want you to work with a partner to look at your fraction strips again. See if you can find other equivalent fractions, shaded or unshaded. Draw and label them on your personal white board. For example, using my fraction strips, I can see that $\frac{2}{2}$ and $\frac{4}{4}$ are equivalent. Fourths are just halves cut in half again. Be ready to explain how you know, just like I did.

S: (Possible answers other than those already discussed: $\frac{2}{2}$, $\frac{4}{4}$, $\frac{8}{8}$, $\frac{3}{3}$, and $\frac{6}{6}$; $\frac{3}{4}$ and $\frac{6}{8}$; and $\frac{2}{3}$ and $\frac{4}{6}$.)

MP.3

T: (Have students share their work.) Let's look at $\frac{2}{3}$ and $\frac{4}{6}$. Talk with your partner. Do you notice a relationship between the numbers in these fractions?

S: 3 is half of 6, and 2 is half of 4. → That's true. If you make 2 copies of $\frac{2}{3}$, then you get $\frac{4}{6}$. → I see what you mean about the numbers doubling, but it's not really 2 copies when you look at the fraction strips. Thirds are larger than sixths. → The numbers double because you're cutting each third into 2 equal parts to get sixths. But that actually makes the pieces get smaller, even though the number of pieces is doubled. It's still the same amount.

T: Now, look at $\frac{3}{4}$ and $\frac{6}{8}$. Does the same pattern you just noticed apply to these fractions?

S: (Discuss.)

NOTES ON MULTIPLE MEANS OF ENGAGEMENT:

Challenge students working above grade level to collect the data presented (e.g., sets of equivalencies) and organize it in a table or graph. Guide them to analyze the organized data and draw conclusions. Ask (for example), "Which fraction has more equivalent fractions? Why?"

It may be a good idea to have students repeat the process with whole number fractions if they are unsure.

T: I'm hearing you say that the numbers in these equivalent fractions doubled. Look again at these equivalent fractions: $\frac{2}{3}$ and $\frac{4}{6}$. What fraction would we get if we doubled the 4 and 6 in $\frac{4}{6}$?

S: $\frac{8}{12}$.

T: (Pass out 3 fraction strips to each student.) Fold your strips into thirds, sixths, and twelfths. Label the unit fractions. Then, shade $\frac{2}{3}$, $\frac{4}{6}$, and $\frac{8}{12}$ to compare. Is $\frac{8}{12}$ equivalent to $\frac{2}{3}$ and $\frac{4}{6}$?

S: They are equivalent!

T: What did we do to the equal parts each time to make the number of shaded parts and total number of parts double?

S: We cut them in 2. Thirds get cut in 2 to make sixths, and sixths get cut in 2 to make twelfths.

T: Did the whole change?

S: Nope, it just has more equal parts.

T: What happens to the shaded area?

S: It stays the same size.

This work is derived from Eureka Math ™ and licensed by Great Minds. ©2015-Great Minds. eureka math.org
This file derived from G3-M5-TE-1.3.0-06.2015
This work is licensed under a Creative Commons Attribution-NonCommercial-ShareAlike 3.0 Unported License.

T: So, the fractions are…?

S: Equivalent!

Have students glue the equivalent fractions into their math journals and label them.

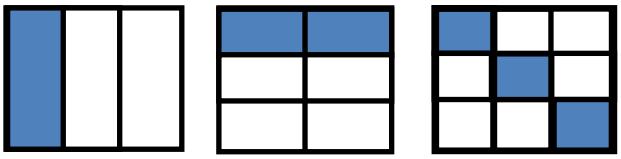

Show the pictorial models to the right.

T: Let's look at a different model. These 3 wholes are the same. Name the shaded fraction as I point to the model.

While pointing to each model, label with student responses: $\frac{1}{3}, \frac{2}{6}$, and $\frac{3}{9}$.

T: Are these fractions equivalent? Work with your partner to use the number line to prove your answer. Be ready to share your thinking.

After students work, have pairs share at tables, or select partners to present different methods to the class. Provide other examples using pictorial models and the number line as necessary.

NOTES ON MULTIPLE MEANS OF REPRESENTATION:

Celebrate and encourage English language learners' use of math language in English. In the Problem Set, encourage learners to whisper the unit fraction, whisper count the shaded units, and whisper the shaded fraction as they write.

Problem Set (10 minutes)

Students should do their personal best to complete the Problem Set within the allotted 10 minutes. For some classes, it may be appropriate to modify the assignment by specifying which problems they work on first. Some problems do not specify a method for solving. Students should solve these problems using the RDW approach used for Application Problems.

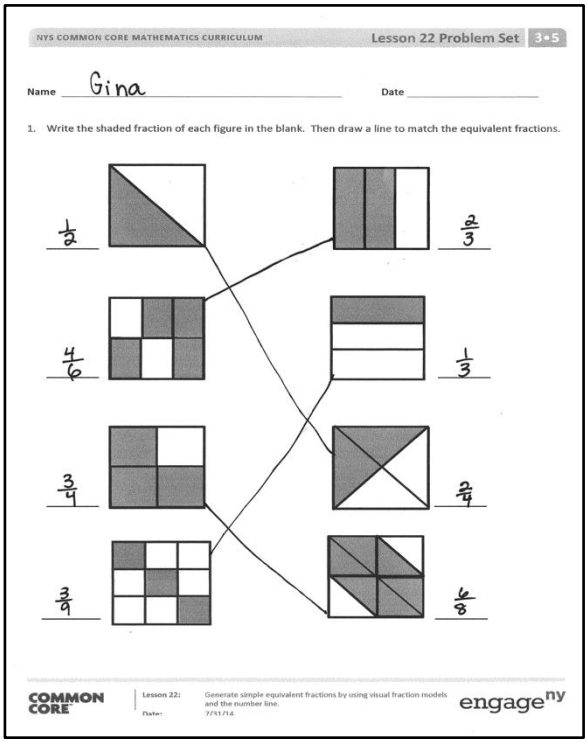

NYS COMMON CORE MATHEMATICS CURRICULUM Lesson 22 Problem Set 3•5

Name Gina Date

1. Write the shaded fraction of each figure in the blank. Then draw a line to match the equivalent fractions.

$\frac{1}{2}$ $\frac{2}{3}$ $\frac{4}{6}$ $\frac{1}{3}$ $\frac{3}{4}$ $\frac{2}{4}$ $\frac{3}{9}$ $\frac{6}{8}$

COMMON CORE Lesson 22: Generate simple equivalent fractions by using visual fraction models and the number line. engage^ny

Student Debrief (10 minutes)

Lesson Objective: Generate simple equivalent fractions by using visual fraction models and the number line.

The Student Debrief is intended to invite reflection and active processing of the total lesson experience.

Invite students to review their solutions for the Problem Set. They should check work by comparing answers with a partner before going over answers as a class. Look for misconceptions or misunderstandings that can be addressed in the Student Debrief. Guide students in a conversation to debrief the Problem Set and process the lesson.

This work is derived from Eureka Math ™ and licensed by Great Minds. ©2015-Great Minds. eureka math.org
This file derived from G3-M5-TE-1.3.0-06.2015
This work is licensed under a Creative Commons Attribution-NonCommercial-ShareAlike 3.0 Unported License.

Any combination of the questions below may be used to lead the discussion.

- What did you notice about the models in Problem 1?
- In Problem 1, which shapes were most difficult to match? Why?
- What might be another way to draw a fraction equivalent to $\frac{3}{4}$?
- Look at Problem 2. What pattern do you notice between the 3 sets of models?
- How does the pattern you noticed in Problem 2 relate to other parts of today's lesson?

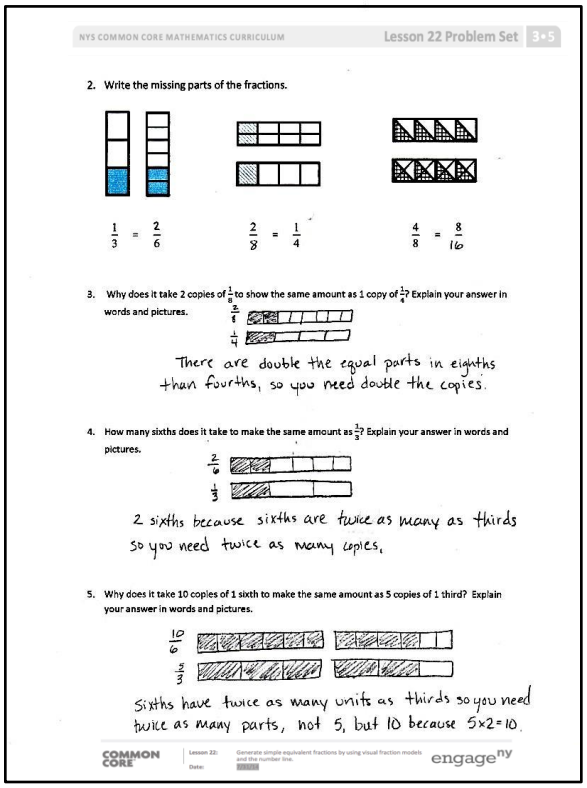

NYS COMMON CORE MATHEMATICS CURRICULUM Lesson 22 Problem Set 3•5

2. Write the missing parts of the fractions.

$\frac{1}{3} = \frac{2}{6}$ $\frac{2}{8} = \frac{1}{4}$ $\frac{4}{8} = \frac{8}{16}$

3. Why does it take 2 copies of $\frac{1}{8}$ to show the same amount as 1 copy of $\frac{1}{4}$? Explain your answer in words and pictures.

$\frac{2}{8}$
$\frac{1}{4}$

There are double the equal parts in eighths than fourths, so you need double the copies.

4. How many sixths does it take to make the same amount as $\frac{1}{3}$? Explain your answer in words and pictures.

$\frac{2}{6}$
$\frac{1}{3}$

2 sixths because sixths are twice as many as thirds so you need twice as many copies.

5. Why does it take 10 copies of 1 sixth to make the same amount as 5 copies of 1 third? Explain your answer in words and pictures.

$\frac{10}{6}$
$\frac{5}{3}$

Sixths have twice as many units as thirds so you need twice as many parts, not 5, but 10 because 5×2=10.

COMMON CORE Lesson 22: Generate simple equivalent fractions by using visual fraction models and the number line. Date: engage^ny

Exit Ticket (3 minutes)

After the Student Debrief, instruct students to complete the Exit Ticket. A review of their work will help with assessing students' understanding of the concepts that were presented in today's lesson and planning more effectively for future lessons. The questions may be read aloud to the students.

This work is derived from Eureka Math ™ and licensed by Great Minds. ©2015-Great Minds. eureka math.org
This file derived from G3-M5-TE-1.3.0-06.2015
This work is licensed under a Creative Commons Attribution-NonCommercial-ShareAlike 3.0 Unported License.

Name _____ Date _____

1. Write the shaded fraction of each figure on the blank. Then, draw a line to match the equivalent fractions.

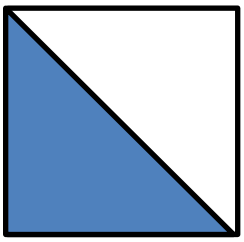

_____

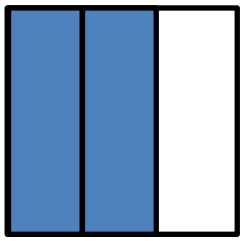

_____

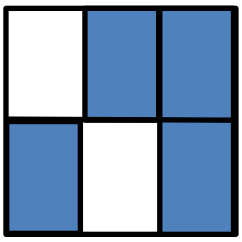

_____

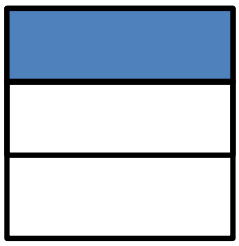

_____

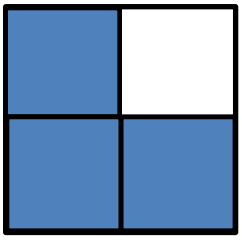

_____

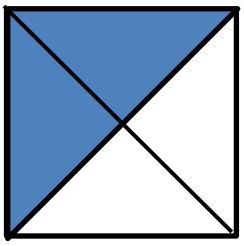

_____

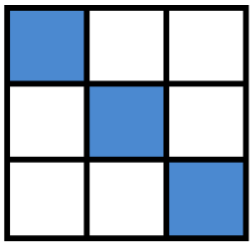

_____

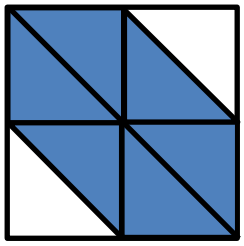

_____

This work is derived from Eureka Math ™ and licensed by Great Minds. ©2015-Great Minds. eureka math.org
This file derived from G3-M5-TE-1.3.0-06.2015

This work is licensed under a Creative Commons Attribution-NonCommercial-ShareAlike 3.0 Unported License.

2.

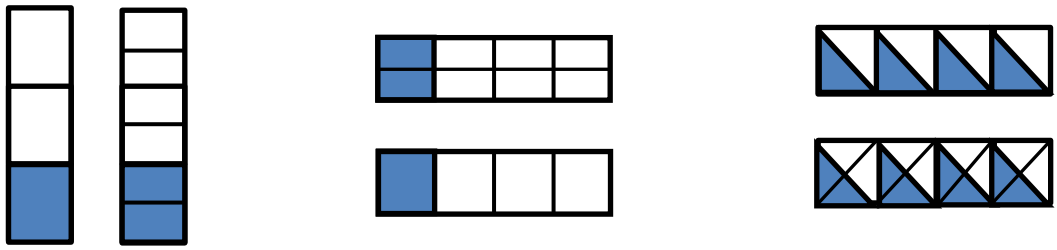

Write the missing parts of the fractions.

$\frac{1}{3} = \frac{\square}{6}$ $\qquad$ $\frac{\square}{\square} = \frac{1}{4}$ $\qquad$ $\frac{4}{8} = \frac{\square}{\square}$

3. Why does it take 2 copies of $\frac{1}{8}$ to show the same amount as 1 copy of $\frac{1}{4}$? Explain your answer in words and pictures.

4. How many sixths does it take to make the same amount as $\frac{1}{3}$? Explain your answer in words and pictures.

5. Why does it take 10 copies of 1 sixth to make the same amount as 5 copies of 1 third? Explain your answer in words and pictures.

This work is derived from Eureka Math ™ and licensed by Great Minds. ©2015-Great Minds. eureka math.org
This file derived from G3-M5-TE-1.3.0-06.2015
This work is licensed under a Creative Commons Attribution-NonCommercial-ShareAlike 3.0 Unported License.

Name _____ Date _____

1. Draw and label two models that show equivalent fractions.

2. Draw a number line that proves your thinking about Problem 1.

This work is derived from Eureka Math ™ and licensed by Great Minds. ©2015-Great Minds. eureka math.org
This file derived from G3-M5-TE-1.3.0-06.2015

This work is licensed under a Creative Commons Attribution-NonCommercial-ShareAlike 3.0 Unported License.

Name _____ Date _____

1. Write the shaded fraction of each figure on the blank. Then, draw a line to match the equivalent fractions.

_____ 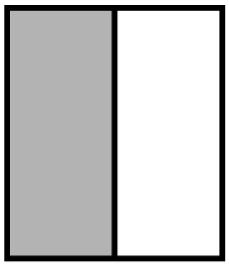

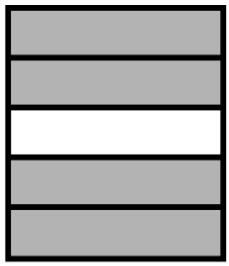 _____

_____ 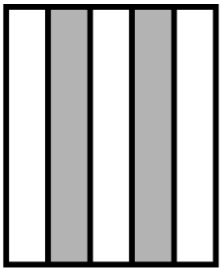

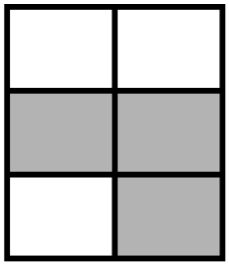 _____

_____ 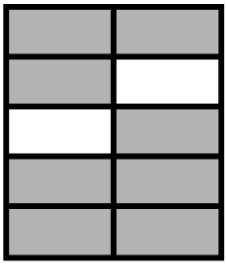

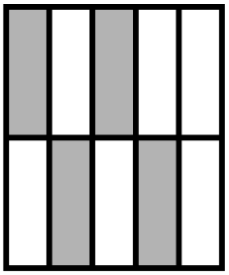 _____

_____ 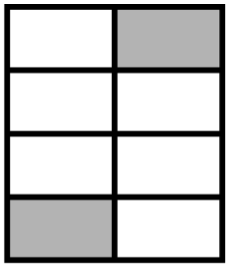

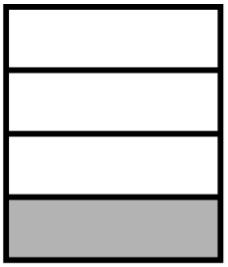 _____

This work is derived from Eureka Math ™ and licensed by Great Minds. ©2015-Great Minds. eureka math.org
This file derived from G3-M5-TE-1.3.0-06.2015

This work is licensed under a Creative Commons Attribution-NonCommercial-ShareAlike 3.0 Unported License.

2. Complete the fractions to make true statements.

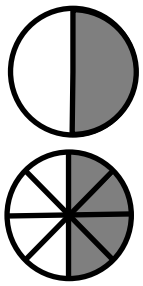

$\frac{1}{2} = \frac{4}{}$

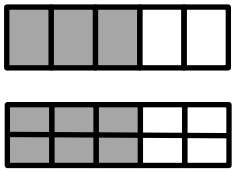

$\frac{3}{5} = \frac{}{10}$

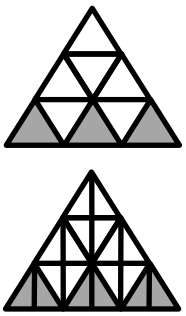

$\frac{3}{9} = \frac{6}{}$

3. Why does it take 3 copies of $\frac{1}{6}$ to show the same amount as 1 copy of $\frac{1}{2}$? Explain your answer in words and pictures.

4. How many ninths does it take to make the same amount as $\frac{1}{3}$? Explain your answer in words and pictures.

5. A pie was cut into 8 equal slices. If Ruben ate $\frac{3}{4}$ of the pie, how many slices did he eat? Explain your answer using a number line and words.

This work is derived from Eureka Math ™ and licensed by Great Minds. ©2015-Great Minds. eureka math.org
This file derived from G3-M5-TE-1.3.0-06.2015
This work is licensed under a Creative Commons Attribution-NonCommercial-ShareAlike 3.0 Unported License.